Questions *Microeconomics* (with answers)

3 Consumer choice

01 a

Budget line

A consumer spends his income of 300 on good A or on good B or on any combination of A and B. One unit of A costs 3 and one unit of B 5. Draw a budget line.

01 b

Budget line (01 a continued)

In the case of 01 a, income rises from 300 to 360, other things remaining equal. Draw an additional new budget line to illustrate the change.

01 c

Budget line (01 a continued)

In the case of 01 a, the price of 1 unit of B falls from 5 to 4, other things remaining equal. Draw an additional new budget line to illustrate the change.

02

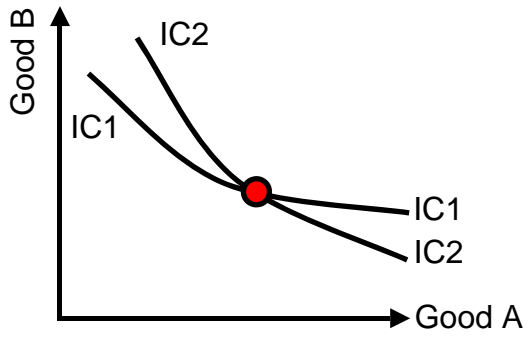

Indifference curve1

Explain why indifference curves (IC) cannot cross as follows:

03

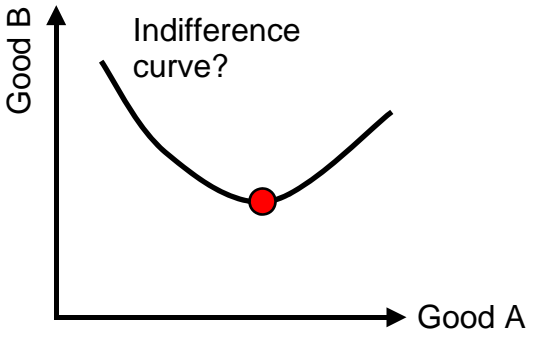

Indifference curve 2

Can an indifference curve look like that?

04 Consumer choice

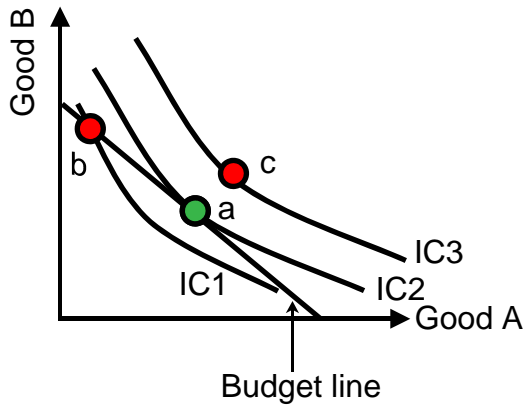

Explain why the consumer chooses neither b nor c, but a.

05 Complements and substitutes

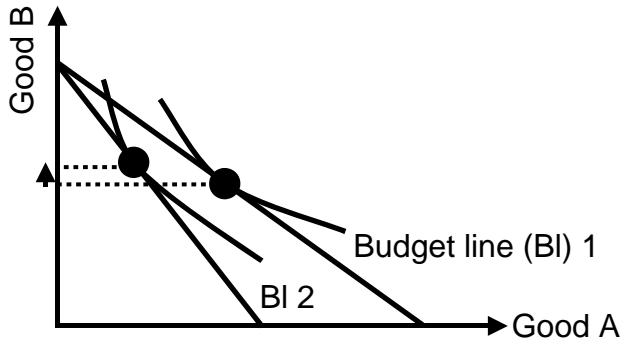

The price of good A rises. Are A and B complements or substitutes?

06 Normal and inferior goods

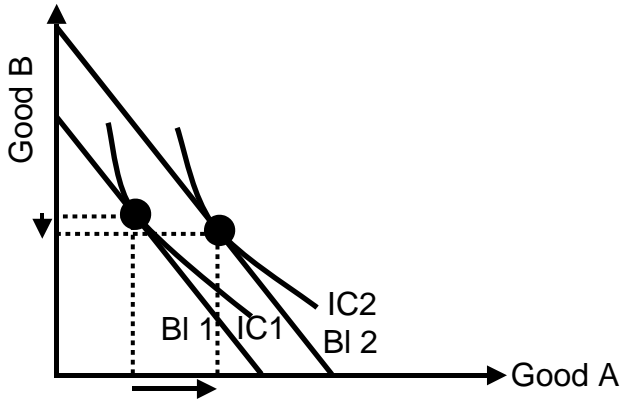

The income of a consumer rises. Are A and B normal or inferior goods?

→ Answers. Click here!