Questions *Microeconomics* (with answers)

1a Markets, demand and supply

01 Price and quantity 1

Price	Demand	Supply
0	100	0
1	80	30
2	60	60
3	40	90
4	20	120
5	0	150

① Draw demand and supply using a graph.
② Describe the situation if
- Price = 1
- Price = 4

02 Price and quantity 2

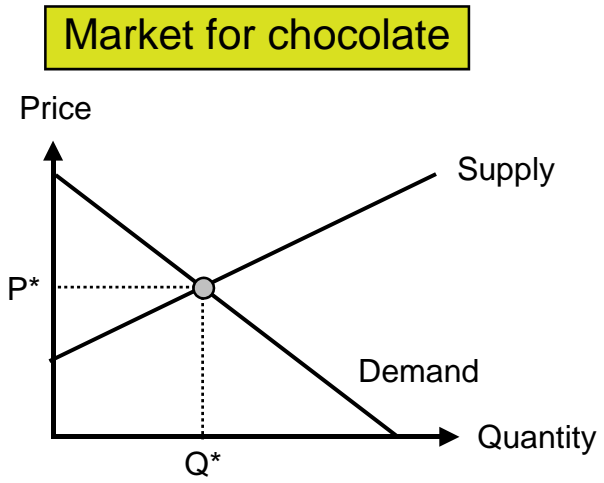

What happens to equilibrium price P* and equilibrium quantity Q* if
① the price of cocoa falls;
② people become more health conscious and consume less calories;
③ both the price of cacao falls and people become more health conscious and consume less calories?

03 Price and quantity 3

Demand = 2200 - 200P (P = Price)
Supply = 800 + 500P

Calculate the equilibrium price and the equilibrium quantity.

04 Movements along the demand curve vs shifts in demand

True or false? "If the price of a good falls, demand increases."

05 Shifts in demand and in supply

Answer these questions in the cases ①, ②, ③ and ④: .

- Is supply or demand affected?
- Is supply or demand increasing or decreasing?
- What happens to the equilibrium price and to the equilibrium quantity?

① The good becomes fashionable.
② Input prices fall.
③ Income rises (normal good).
④ Higher consumption taxes are introduced.

06 Consumer and producer surplus

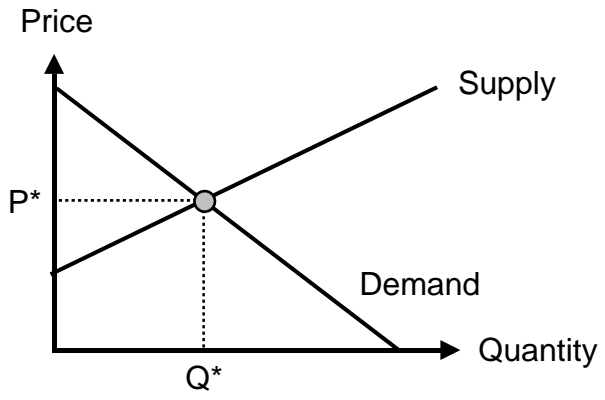

Determine the consumer and the producer surplus:

07 Normal and inferior goods

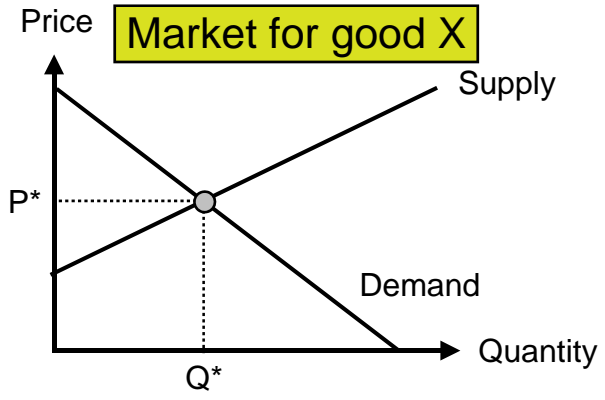

Now incomes fall. What happens to the market for good X if
① X is a normal good;
② X is an inferior good?
Use graphs to answer these questions.

08	**Substitutes and complements** Good A and good B are related to each other, either being substitutes or complements. Now the price of good B rises. Illustrate the impact on the market for good A (with graphs) if ① A and B are substitutes; ② A and B are complements.
09	**Minimum price** 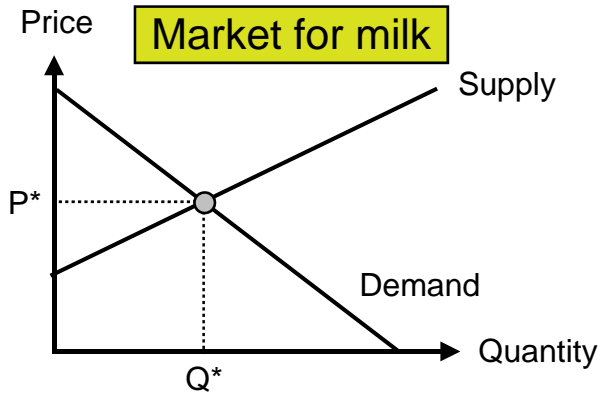 The government imposes a minimum price. Illustrate the impact on the market for milk.
10	**Maximum price** 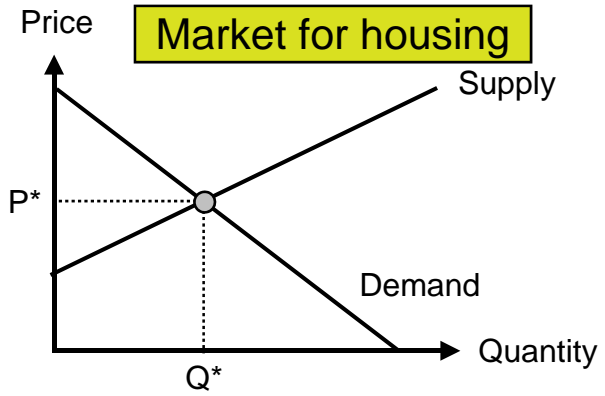 The government imposes a maximum price. Illustrate the impact on the market for housing.

To 1b Markets, demand and supply (Multiple choice)

→ Answers. Click here!